ZOEK DE *VEILIGE* ROUTE (1)

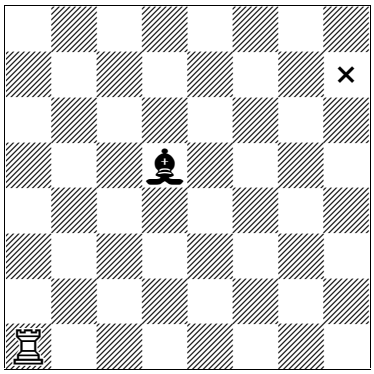

Hoe komt het witte stuk in ***twee zetten*** *"veilig"* bij het kruisje (×)?

Het witte stuk mag niet slaan.

[1]

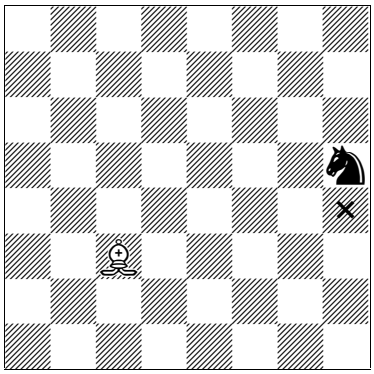

[2]

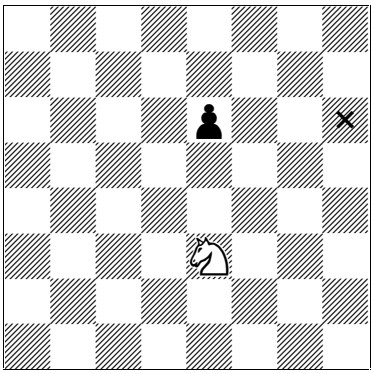

[3]

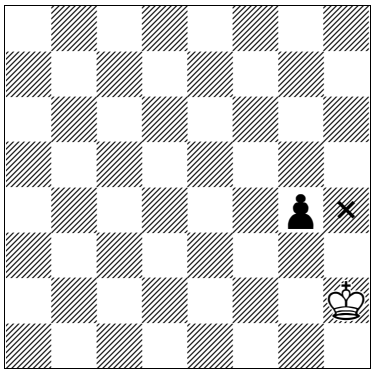

[4]

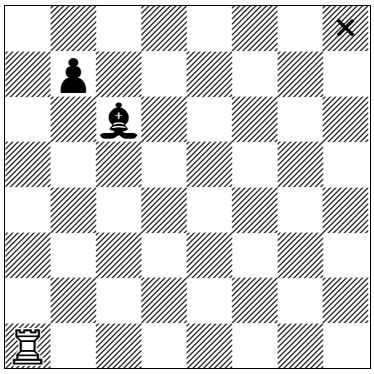

[5]

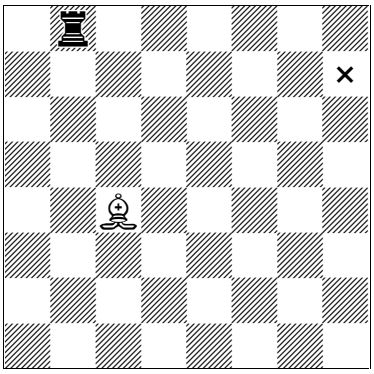

[6]

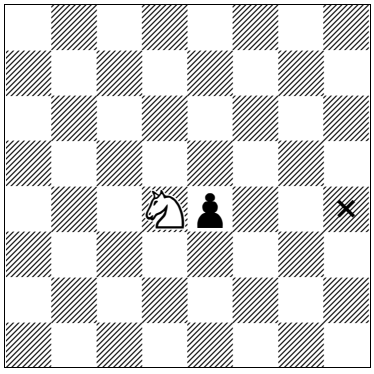

[7]

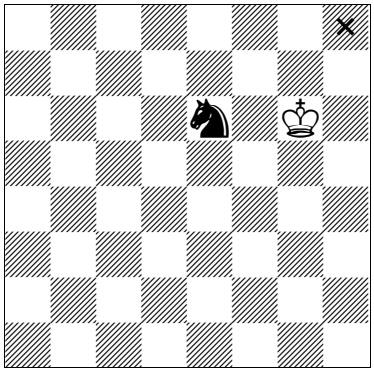

[8]

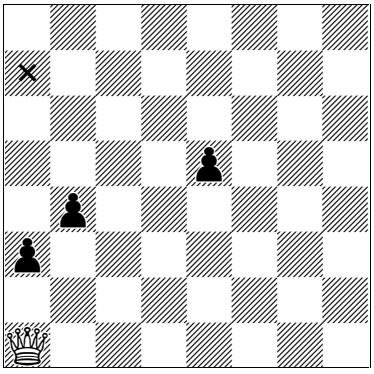

[9]

© Chessed 2007 / 2018

Eddy Sibbing, mei 2018

ZOEK DE *VEILIGE* ROUTE (2)

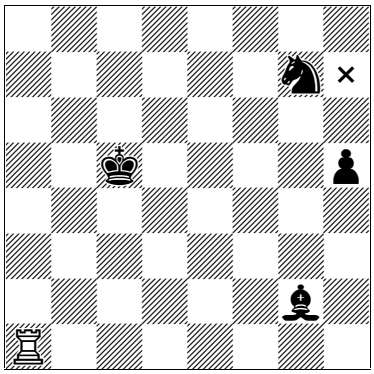

Hoe komt het witte stuk in ***drie zetten*** “veilig” bij het kruisje (×)?

Het witte stuk mag niet slaan.

[1]

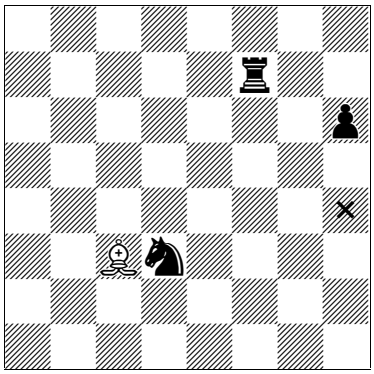

[2]

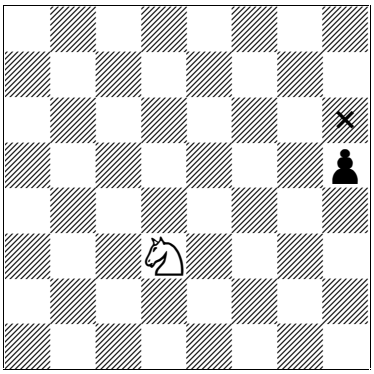

[3]

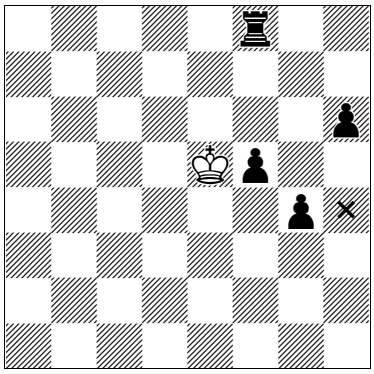

[4]

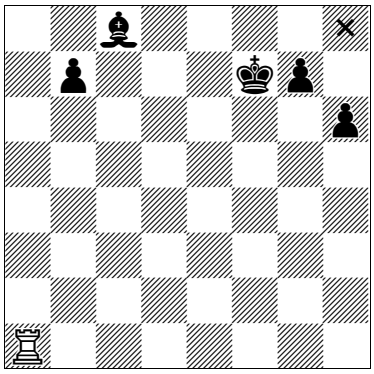

[5]

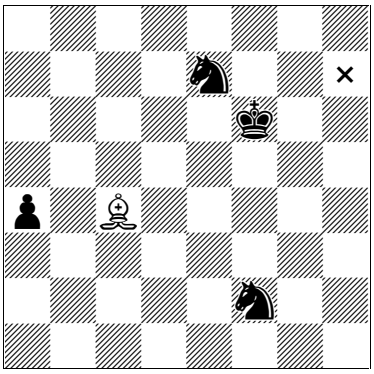

[6]

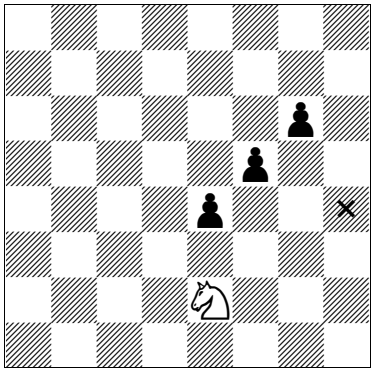

[7]

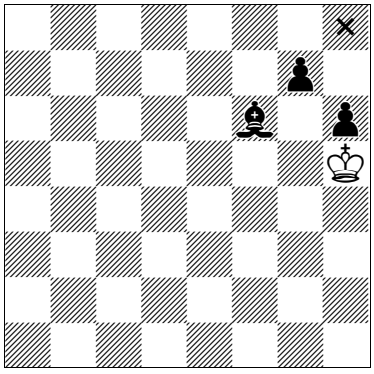

[8]

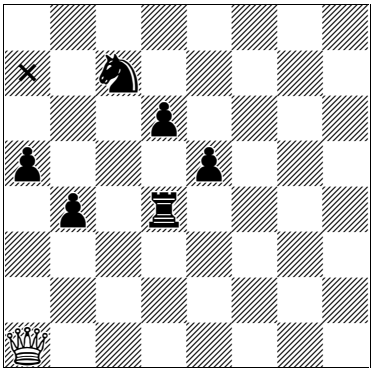

[9]

© Chessed 2007 / 2018

Eddy Sibbing, mei 2018

ZOEK DE VEILIGE ROUTE (3)

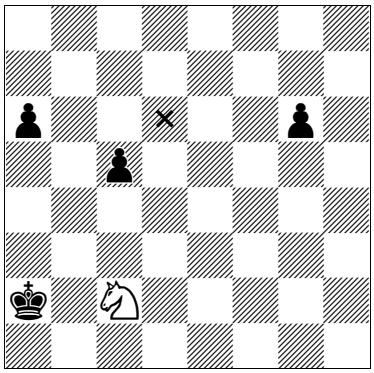

Hoe komt het witte stuk in ***drie zetten*** “veilig” bij het kruisje (×)?

[1]

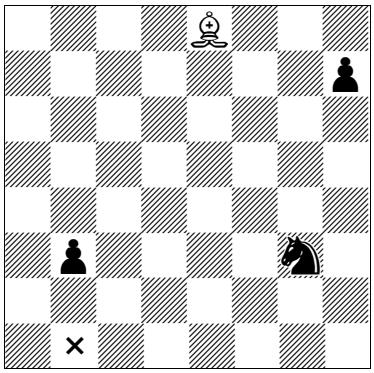

[2]

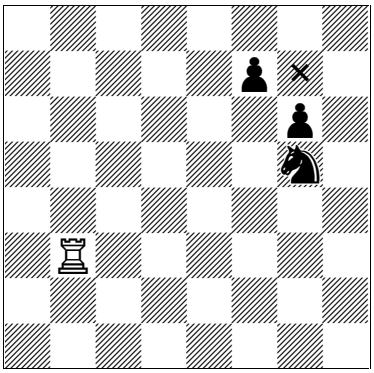

[3]

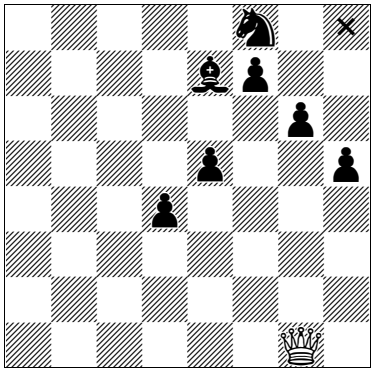

[4]

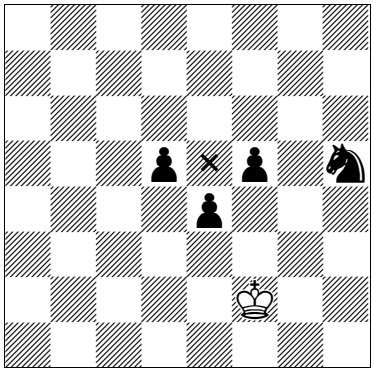

[5]

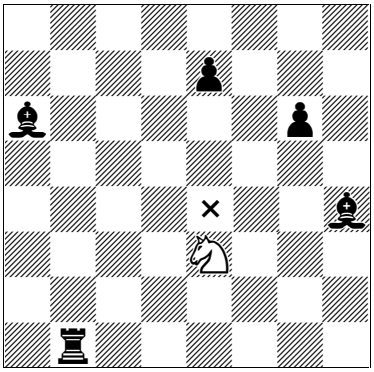

[6]

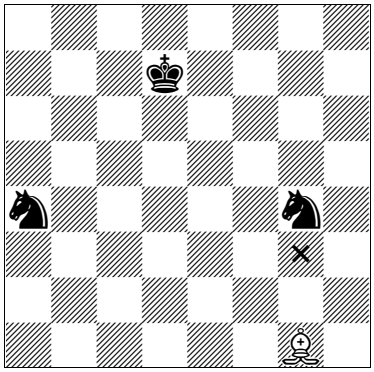

[7]

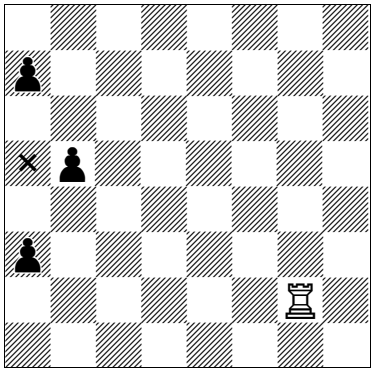

[8]

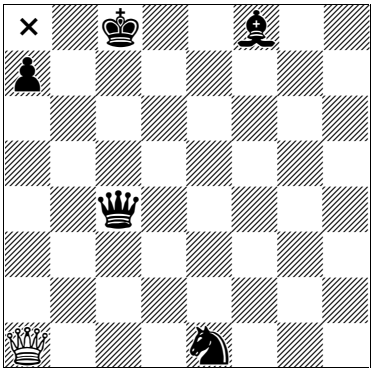

[9]

© Chessed 2007 / 2018

Eddy Sibbing, mei 2018